Sant Nirankari Public School, Malviya Nagar

Worksheet-1

Subject- English Class- IV

Date 02-04-2020

Date of Submission 04-04-2020

1. Read these lines carefully .

I think that I shall never see,
A poem as lovely as a tree.
A tree that looks at God all day,
And lifts her leafy arms to pray,
A tree that may in summer wear,
A nest of robins in her hair.

Choose the correct option:

i. What does the poet compare tree to ?
   (a) a lovely poem
   (b) a lovely sunshine
ii. What does the tree look at all day?
   (a) god
   (b) poet
iii. Which bird nests herself in this tree?
   (a) Robin
   (b) Peacock

2. Adjectives are the words that describe nouns (people, place, thing or feelings). For example: tall tree, beautiful girl, happy child etc.

Fill in the blanks with adjectives using the helpbox.

red, little, pretty, large, fast

(a) Danny caught the _____ ball.
(b) The dog found a _____ stick.
(c) My mom is a _____ lady.
(d) The _____ tree is easy to climb.
(e) Riya likes to ride in _____ cars.

3. Here are some sentences. Circle the adjectives. (There can be more than one adjectives in a sentence):
   (a) This interesting story is about foolish men.
   (b) The noisy class was punished.
   (c) Little Ankita loves to play with her tiny dolls.
   (d) Thirty six children went in a queue to the library.
   (e) The blue bottle was kept in the chilling freezer.

SANT NIRANKARI PUBLIC SCHOOL, MALVIYA NAGAR
WORKSHEET-2
SUBJECT- ENGLISH CLASS- IV
Date-06-04-2020
Date of Submission 10-04-2020

English vocabulary building is very easy, if you are consistent in using dictionary and playing around with new words learnt.

1. Learn and write the following words and their meaning.
   i. Accusing - blaming
   ii. Appreciate - to value or regard highly
   iii. Accesible - able to be reached
   iv. Chores - a routine task
   v. Curiosity - the desire to learn or know about anything

2. Here some alphabets are mixed, if you unscramble them a new word is created. You can use the given hints and help box.

weekend, occasionally, thunderbolt, demonstrate

   i. Flash of lightning TRUDHTLOBNE _____
   ii. Towards the end of a week EWEKDNE _____
   iii. Once in a while CLNOACOSIALY _____
   iv. Show in a practical way ETAMONDESRT _____

3. Put these words in alphabetical order.

banana	monkey	apple	pineapple	Caterpillar
school	student	Soldier	chart	angle
father	insect	purple	dark	time

Ans

4. Write a paragraph on any one of the following topics.
   i. Importance of trees
   ii. Kindness and generosity

SANT NIRANKARI PUBLIC SCHOOL, MALVIYA NAGAR

SUBJECT-ENGLISH CLASS-IV

WORKSHEET-3

Date- 09-04-2020

Date of Submission – 13-04-2020

1. Read the lines carefully and answer the questions.

Pam was reading a good book. The story was about an elephant. The elephant was special. He could talk and he could turn the peanuts into gold. Pam told her friends about the elephant in the story. The next day, her class went to the zoo. Pam was able to see a real elephant there.

i. Choose the another word for 'finished' :

a) done b) start c) new

ii. Find out the opposite of the following words from the passage.

a)bad - b) previous day-

iii. State whether the statements are true or false.

a) The elephant could turn peanuts into gold. _____

b) Pam was listening a song. _____

iv. Why was the elephant in Pam's book special?

Ans- The elephant in Pam's book was special because he could_____and_____.

2. Learn and write the word-meanings.

i. Idle - not working or active
ii. Excursion - a short trip
iii. Frightened - afraid
iv. Massive - huge
v. Savage - cruel
vi. Territory - area
vii. Significant - important

viii. Span - period

Antonyms are words with opposite meaning. Example: fast – slow.

3. Choose the antonyms of underlined words.

   i. I sold my old bike to Lisa.

      a) new b)bought

   ii. School will be closed on Monday.

      a) near b) opened

   iii. I am sure she was telling the truth.

      a) correct b) lie

   iv. My father told me to give some food to the poor lady.

      a)big b) rich

- A word that modifies a verb, adjective, various type of words, phrases, clauses or another adverb is called adverb.
- Adverbs are usually formed by adding 'ly' to the adjective. For example: interesting + ly = interestingly.
- If adjective ends in 'le' drop the 'le' and add 'ly'
  Simple – le+ly= simply.

4. Change the following adjectives into adverbs.

i. responsible -

ii. near -

iii. fast -

iv.notable -

5. Write a letter to your friend congratulating him/her on his/her success in examination.

SANT NIRANKARI PUBLIC SCHOOL, MALVIYA NAGAR

SUBJECT-ENGLISH CLASS-IV

WORKSHEET-4

Date 13-04-2020

Date of Submission 16-04-2020

1. Read the passage carefully and answer the questions.

Tourists are people who travel for fun. Tourists visit places in the world. Those who want to ski or snowboard have to go to mountains. Those, who like to surf or swim travel to oceans. Tourists will travel long distances to see interesting dams and bridges. Hot air balloons are beautiful! Tourists like balloon races, football games and car races. Cities sometimes build special places for the tourists. Tourists visit at museums.

i. _____are people who travel for fun.

a) doctors b) tourists c) teachers

ii. State whether the statements are true or false.

a) Tourists visit at museums. _____

b) Hot air balloons are not beautiful! _____

iii. Complete the sentence.

a) Tourists will travel long_____.

b) Those, who like_____.

iv. Which races tourists like the most?

Ans- Tourists like _____ and _____ the most.

2. Learn and write the word-meanings.

i. Fence - bordering a field
ii. Defend - to protect from harm
iii. Invaders -attackers
iv. Panic - react in fear
v. Meager - insufficient
vi. Pleaded -requested

vii. Nutritious - healthy
viii. Valuable -of high price
ix. Unemployed –without a job
x. Vanishing - disappearing from sight

3. Pronouns are words that can be used in place of nouns. **Example: I, He, She, It, You, We, They etc.**

- **We** are not coming.
- **He** is my brother.
- **They** do not like pancakes.

(Note: The pronoun 'I' is always written with a capital letter.)

Put the correct pronoun in the blank space.

i) My name is Sam _____am six years old. (I / He)
ii) I have a brother. _____ is ten years old. (He / She)
iii) I also have a sister. _____ is three years old. (He / She)
iv) My father and mother are very nice._____ love us very much. (We / They)
v) Tina and Robin are my friends. _____like to play together. (We / They)

4. Choose pronouns from the help box to replace the underlined words in the sentences and rewrite the sentences.

they, her, him, it, we, she, he,

i. My father called me, so I went to see my father.
ii. The girl broke the window.
iii. I saw the book on the table.
iv. The children did the work on time.
v. Rohit gave the pencil to Meera.

SANT NIRANKARI PUBLIC SCHOOL,MALVIYA NAGAR

CLASS – IV SUBJECT- ENGLISH

WORKSHEET-5

Date 16-04-2020

Date of Submission 20-04-2020

Conjunctions are joining words.

For example – and , but , because , or

Rohan and Shyam are best friends. Here the word and is a conjunction.

1. Fill in the blanks with and or but.
   i. Jaya opened the cage____ let the bird fly.
   ii. I like to play many games_____ I like football most.
   iii. The cat is sleeping on a red_____ white mat.
   iv. I don't like to draw_____ I like to colour.
   v. I can fly a kite _____ Rohan can't.
   vi. Karan _____ Priya are siblings.
   vii. The apple is red _____juicy.
2. Choose the correct option.
   i. My name is Ali_____I am your new classmate. (and/so/but)
   ii. I like picture books_____I don't like scary stories.(and/but/because)
   iii. The children could not play outside_____it was raining.(so/and/because)
   iv. I like idlis_____dosas.(but/and/because)
   v. I just had some fruit_____I am not hungry.(so/but/and)
3. Fill in the blanks with suitable conjunctions.

   i. They were hungry_____ they did not eat anything.
   ii. I bought an apple_____ ate it.
   iii. He told us a joke____we laughed.
   iv. She switched off the lights_____ went to sleep.
4. Learn and write the following word – meanings.
   i. Adverse – unfavourable
   ii. Astonish- surprise
   iii. Complication – difficulties
   iv. Petal- a flower's coloured leaves
   v. Judiciously – with good judgement

SANT NIRANKARI PUBLIC SCHOOL

MALVIYA NAGAR

CLASS IV

EVS

WORKSHEET 1

Date :1st April'20

Date of submission: 3rd April'20

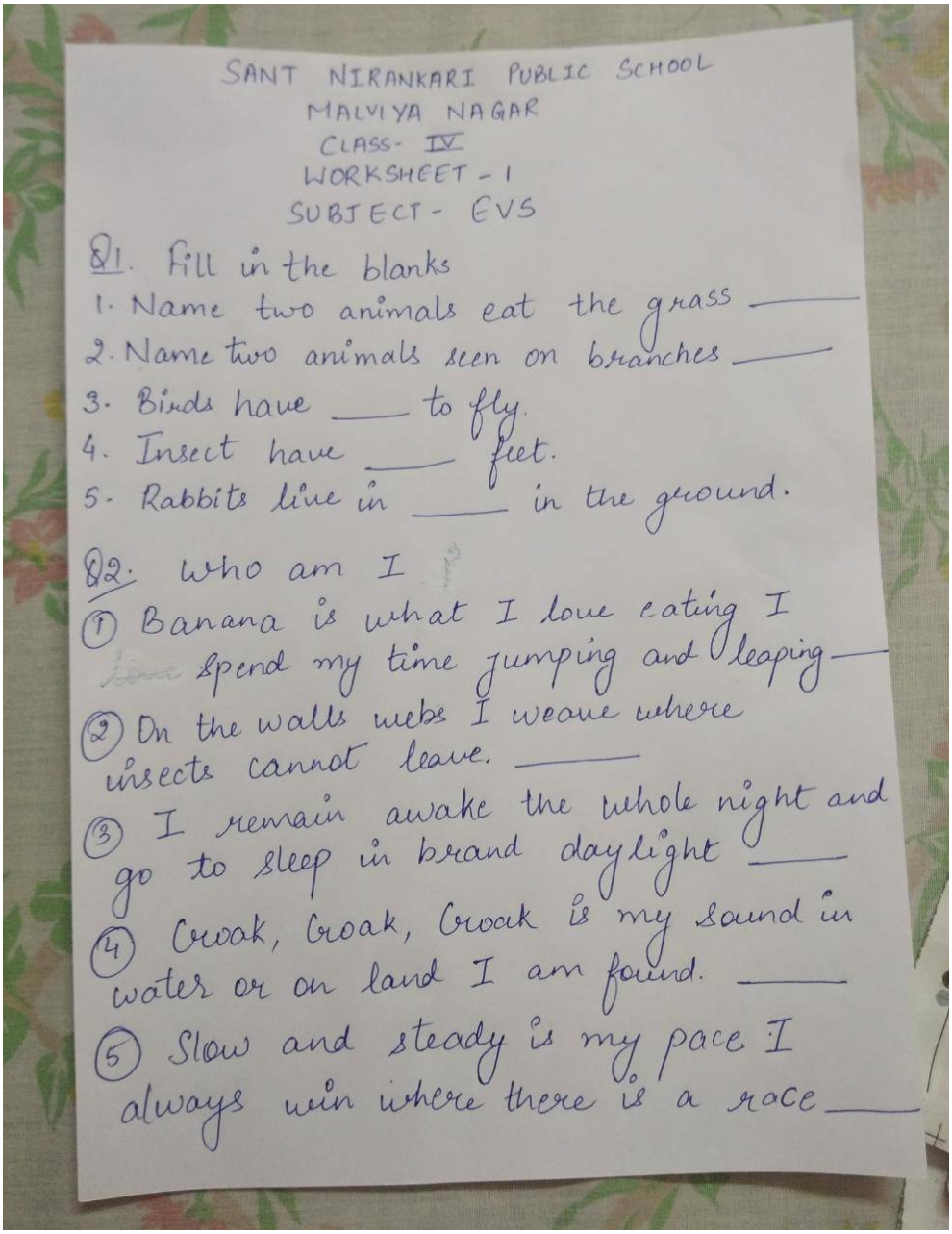

SANT NIRANKARI PUBLIC SCHOOL
MALVIYA NAGAR
CLASS- IV
WORKSHEET - 1
SUBJECT - EVS

Q1. Fill in the blanks

1. Name two animals eat the grass _____
2. Name two animals seen on branches _____
3. Birds have ____ to fly.
4. Insect have ____ feet.
5. Rabbits live in _____ in the ground.

Q2. Who am I

(1) Banana is what I love eating I spend my time jumping and leaping ____
(2) On the walls webs I weave where insects cannot leave. _____
(3) I remain awake the whole night and go to sleep in brand daylight _____
(4) Croak, Croak, Croak is my sound in water or on land I am found. _____
(5) Slow and steady is my pace I always win where there is a race _____

SANT NIRANKARI PUBLIC SCHOOL

MALVIYA NAGAR

CLASS IV

EVS

WORKSHEET 2

Date :4th April'20

Date of submission: 6th April'20

SANT NIRANKARI PUBLIC SCHOOL
MALVIYA NAGAR
SUBJECT- EVS
WORKSHEET - 2

Q1 Match the following.

a) Sense of sight	Tongue
b) Sense of hearing	Eye
c) Sense of taste	Nose
d) Sense of smell	Skin
e) Sense of touch	Ear

Q2 Answer the following questions

a) Write any four natural sources of water?

_____

b) who all live with you in your house?

_____

c) who help you to clean the house?

_____

d) Name any five vegetables?

_____

SANT NIRANKARI PUBLIC SCHOOL

MALVIYA NAGAR

CLASS IV

EVS

WORKSHEET 3

Date :8th April'20

Date of submission: 10thApril'20

SANT NIRANKARI PUBLIC SCHOOL
MALVIYA NAGAR
SUBJECT: EVS CLASS: IV
WORKSHEET 3

1. Tick (✓) the correct answers.

(a) My father's wife is my

a) aunt ☐ b) mother ☐ c) maternal aunt ☐

b) In the morning, we take bath in

a) drawing room ☐ b) kitchen ☐ c) bathroom ☐

c) An animal that stores water in its stomach

a) camel ☐ b) lion ☐ c) crocodile ☐

d) This food is eaten both raw and cooked.

a) potato ☐ b) rice ☐ c) radish ☐

e) This food is deep fried

a) chapatis ☐ b) puris ☐ c) rice ☐

2. Fill in the blanks

a) Bicycles have _____ wheels.

b) _____ has three wheels.

c) _____ is our national bird.

d) _____ is our national flower.

e) We get _____ from plants for making furniture

Q3. Name the following.

a) Two animals that live in water

_____ _____

b) Two animals that live in forest

_____ _____

c) Name two birds that can fly.

_____ _____

d) Name two birds that cannot fly.

_____ _____

e) Name two animals that eat other animals.

_____ _____

SANT NIRANKARI PUBLIC SCHOOL

MALVIYA NAGAR

CLASS IV

EVS

WORKSHEET 4

Date :11th April'20

ACTIVITY SHEET

1- Classify the following games into outdoor games and indoor games.

Carom , Stappoo (Hop-Scotch), Marker Thippi, Ludo, Pithoo, Gilli Danda, Langri Taang, Chess, Snake-Ladder, Kabbadi, Cards, House-house.

Outdoor Games Indoor Game

1._____ 1. _____

2._____ 2. ._____

3. ._____ 3. ._____

4. ._____ 4. ._____

5. ._____ 5. ._____

6. ._____ 6. ._____

2- How many players are needed to play

a) Carrom:-_____

b) Ludo:- _____

c) Chess:-_____

d) Kabaddi:- _____

e) Badminton:-_____

3- Name five games which are played with ball

a) _____

b) _____

c) _____

d) _____

e) _____

SANT NIRANKARI PUBLIC SCHOOL

MALVIYA NAGAR

SUBJECT :EVS CLASS : IV

ASSIGNMENT 5

PART - A

I. Tick (✔) the correct answers.

1. My father's wife is my

(a) aunt ☐ (b) mother ☐ (c) maternal aunt ☐

2. In the morning, we take bath in

(a) drawing room ☐ (b) kitchen ☐ (c) bathroom ☐

3. Tall and strong plants are called

(a) shrubs ☐ (b) herbs ☐ (c) trees ☐

4. A bird's bones are filled with

(a) flesh ☐ (b) air ☐ (c) water ☐

5. An animal that stores water in its stomach

(a) camel ☐ (b) lion ☐ (c) crocodile ☐

6. This food is eaten both raw and cooked.

(a) potato ☐ (b) rice ☐ (c) radish ☐

7. This food is deep fried

(a) chapatis ☐ (b) puris ☐ (c) rice ☐

8. We eat the leaves of .....plant.

(a) carrot ☐ (b) cabbage ☐ (c) ginger ☐

2. **Fill in the blanks.**

1. We must always walk on the _____

2. Children should never _____ on the road.

3. The road must be crossed at the _____ crossing.

4. People should stand in a _____ on the bus stand.

5. We must not run up or down the _____.

6. A _____ is a means of land transport.

7. _____ are the means of water transport .

8. An _____ is the fastest means of transport.

9. The _____ season comes just before summer.

10. We feel cold in the _____ season.

11. We wear raincoats in the _____ season.

12. Trees shed their leaves in the _____ season.

13. The shortest day of the year is _____.

14. The earth is made up of _____ and water.

15. Big seas are called _____.

16. _____ break down into sand and soil.

17. Man has made many _____ on the earth.

18. We should make an effort to _____ the earth.

संत निरंकारी पब्लिक स्कूल
कार्य पत्रिका -6
कक्षा - चतुर्थ
पाठ - 1 भाषा

मंगलवार

Dt.: 21-04-2020
Pg.: Pg-1

अपनी बात को एक दूसरे तक पहुँचाने के लिए हम जिस साधन को अपनाते हैं, उसे भाषा कहते हैं।
भाषा के दो रूप हैं:
1. मौखिक
2. लिखित

1. मौखिक भाषा - जब हम बोलकर और सुनकर अपने विचारों को एक-दूसरे तक पहुँचाते हैं तो यह भाषा का मौखिक रूप है।
2. लिखित भाषा - लिखित का अर्थ है लिखी हुई भाषा जब हम लिखकर और पढ़कर अपने विचार एक दूसरे तक पहुँचाते हैं, तो यह भाषा का लिखित रूप कहलाता है।
अर्थात इस भाषा द्वारा अपनी बात एक दूसरे तक पहुँचाते हैं सभी देशों की अलग-अलग भाषाएँ होती हैं। जैसे -

राज्य	भाषा	राज्य	भाषा
पंजाब	पंजाबी	कश्मीर	कश्मीरी
गुजरात	गुजराती	महाराष्ट्र	मराठी
राजस्थान	राजस्थानी	आंध्र प्रदेश	तेलुगु
केरल	मलयालम	तमिलनाडु	तमिल
असम	असमी	उत्तर प्रदेश	हिंदी
कर्नाटक	कन्नड़	मणिपुर	मणिपुरी

भारत में अनेक भाषाएँ बोली जाती हैं।
→ हिंदी भारत की राजभाषा है।
सभी देशों की अलग-अलग भाषाएँ होती हैं

संत निरंकारी पब्लिक स्कूल
कार्यपत्रिका - 6
कक्षा - चतुर्थ
मंगलवार telco Dt.: 21-05-2020 Pg.:
पाठ - 1 भाषा
Pg-2

प्र०-1 सही शब्द चुनकर खाली स्थान भरिए —

(क) भाषा द्वारा हम अपनी बात एक दूसरे तक पहुँचाते हैं। (मित्र, भाषा)

(ख) पत्र लेखन भाषा का _____ रूप है (लिखित, मौखिक)

(ग) भाषा के दो रूप मौखिक और _____ हैं। (वर्ण, लिखित)

(घ) हिंदी भारत की _____ है। (राजभाषा, संकेतभाषा)

(ङ) बातचीत भाषा का _____ रूप है। (मौखिक, लिखित)

प्र० 2 मिलान कीजिए -

	राज्य		भाषा
(क)	गुजरात	—	पंजाबी
(ख)	पंजाब	—	गुजराती
(ग)	राजस्थान	—	मलयालम
(घ)	कश्मीर	—	राजस्थानी
(ङ)	केरल	-	कश्मीरी

प्र० 3 मिलान कीजिए

	राज्य	भाषा
(क)	आंध्र प्रदेश	तमिल
(ख)	असम	तेलुगु
(ग)	महाराष्ट्र	हिंदी
(घ)	उत्तर प्रदेश	मराठी
(ङ)	तमिलनाडु	असमी

कार्यपत्रिका को पढ़कर उसके सही उत्तर लिखें

संत निरंकारी पब्लिक स्कूल

कार्य पत्रिका - 2

कक्षा - चतुर्थ

Dt. 07-04-2021

Pg.: Pg-1

बादशाह अकबर अपने मंत्री बीरबल को बहुत पसंद करते थे बीरबल की बुद्धि के आगे बड़ों-बड़ों की भी कुछ नहीं चल पाती थी इसी कारण कुछ दरबारी बीरबल से जलते थे। अकबर के एक खास दरबारी जिनका नाम ख्वाजा सरा था उन्हें अपनी विद्या और बुद्धि पर बहुत अभिमान था। वह बीरबल को मूर्ख समझते थे। उनका बस चलता तो वह बीरबल को हिंदुस्तान से निकलवा देते। एक दिन ख्वाजा ने बीरबल को मूर्ख साबित करने के लिए कुछ मुश्किल प्रश्न सोच लिए उन्हें विश्वास था कि बादशाह के उन प्रश्नों को सुनकर बीरबल के छक्के छूट जाएँगे फिर बादशाह मान लेगा कि ख्वाजा सरा के आगे बीरबल कुछ नहीं है। बादशाह के दरबार में अगले दिन ख्वाजा साहब अचकन-पगड़ी पहनकर सिर झुकाकर बोले, "बीरबल बड़ा बुद्धिमान बनता है। मैं चाहता हूँ कि मेरे तीन सवालों के जवाब पूछकर उसके दिमाग की गहराई नाप लें। ख्वाजा के अनुरोध पर अकबर बीरबल को दरबार में बुलाते हैं" राजा बोले बीरबल! परमज्ञानी ख्वाजा सरा तुमसे तीन प्रश्न पूछना चाहते हैं क्या तुम उनके प्रश्नों के उत्तर दे सकोगे? बीरबल बोले जरूर दूंगा आप खुशी से पूछें।"

अकबर ने बीरबल से ख्वाजा सरा का पहला प्रश्न पूछा, "संसार का केंद्र कहा है?" बीरबल ने जमीन पर छड़ी गाड़कर उत्तर दिया, "यही स्थान चारों ओर से दुनिया के बीचों-बीच पड़ता है यदि ख्वाजा सरा को विश्वास न हो तो फीते से सारी दुनिया को नापकर दिखा दें कि मेरी बात गलत है।"

अकबर का दूसरा प्रश्न था, "आकाश में कितने तारे

done

कार्य-पत्रिका - 2

Dt.: 07-04-2020

है? बीरबल ने अपनी चतुराई दिखाते हुए एक भेड़ मंगवाकर उसकी ओर इशारा करते हुए उत्तर दिया कि जितने बाल इस भेड़ के शरीर पर हैं उतने ही आसमान में तारे हैं। अब अकबर ने तीसरा सवाल किया, "संसार की आबादी कितनी है?" बीरबल ने कहा, "जहाँपनाह संसार में लोगों का जीना मरना चलता रहता है जिसकारण संसार की आबादी घटती बढ़ती रहती है। सभी लोगों को इकट्ठा करके उनको गिनकर ही संख्या बताई जा सकती है।" बादशाह तो बीरबल के उत्तरों से संतुष्ट हो गया लेकिन ख्वाजा सरा बोले ऐसे गोलमोल जवाबों से काम नहीं चलेगा बीरबल बोले पहले मेरे जवाबों को गलत साबित कीजिए।

प्र० (क) शब्द अर्थ

1. मूर्ख -
2. अभिमान -
3. संदेह -
4. तुलना -
5. संसार -
6. संतुष्ट -

प्र० (ख) किसने - किससे कहा ?

1. जहाँपनाह! जरूर दूँगा। ____ ____
2. संसार का केंद्र कहाँ है? ____ ____
3. आकाश में कितने तारे हैं? ____ ____

प्र० (ग) उचित शब्द चुनकर रिक्त स्थान भरिए।

[जवाबों, बुद्धिमान, छक्के, बीरबल, मूर्ख]

1. दरबारी ____ से जलते थे।
2. बीरबल को ख्वाजा सरा अपने सामने ____ समझते थे।
3. मेरे ____ को गलत साबित कीजिए।
4. उन्हें विश्वास था कि बादशाह के इन प्रश्नों को सुनकर बीरबल के ____ छूट जाएँगे।
5. बीरबल अपने-आप में बड़ा ____ बनता है।

Sant Nirankari Public School, Malviya Nagar

Class : IV Subject : Mathematics

Worksheet - 1

(Number System) Date: 1/4/2020

Q1> Write in numerals :- (Use Indian Number System)

(a) Forty - four crore thirty - five lakh forty thousand

(b) Three lakh fifteen thousand two hundred sixty

Q2> Write the following numbers in words :-

(a) 2,62,53,952

(b) 70,82,91,094

Q3> Write in expanded form :-

(a) 30,90,50,102

(b) 5,00,45,544

Q4> Write the numeral for each of the following numbers by using International number system.

(a) Six hundred thousand ninety - six

(b) Twenty two million three hundred ten thousand four hundred.

Q5> Write the following numbers according to International number system in words.

(a) 52012459

(b) 645060125

Q6> What numbers do these Roman numerals stand for?

(a) CX (b) LXXI (c) XCVI (d) DCX

Q7) Write the Roman numerals for each of the following:

(a) 208 (b) 370 (c) 523 (d) 162

Q8> Write the place value of digit 7 in 30,76,84,342.

Scanned with CamScanner

Sant Nirankari Public School, Malviya Nagar

Class: IV Subject: Mathematics

Worksheet - 2

(Addition and Subtraction)

Date: 4/4/2020

Q1) Add the following :-

(a)
$$\begin{array}{r} 6212423 \\ +\ 123133 \\ \hline \\ \hline \end{array}$$

(b)
$$\begin{array}{r} 1623143 \\ 60721523 \\ +\ 900000 \\ \hline \\ \hline \end{array}$$

Q2) Subtract the following :-

(a)
$$\begin{array}{r} 67292162 \\ -\ 6029312 \\ \hline \\ \hline \end{array}$$

(b)
$$\begin{array}{r} 95200728 \\ -\ 89299989 \\ \hline \\ \hline \end{array}$$

Q3) Arrange in columns and find the following

(a) 1,43,256 + 1,23,146

(b) 43,83,204 − 13,79,599

(c) 6,92,56,325 − 1,00,00,000

(d) 7,43,925 + 5,12,45,678

Scanned with CamScanner

Sant Nirankari Public School, Malviya Nagar

Class: IV Subject: Mathematics

Date / / Worksheet - 3 Page no.

(Multiplication) Date: 8/4/2020

Q1> Find the product:-

(a) 822
× 9

(b) 701
× 5

(c) 3539
× 4

(d) 2041
× 2

Q2> Fill ups:-

(a) 7 × 8 = _____

(b) 9 × 3 = _____

(c) 40 × 10 = _____

(d) 60 × 2 = _____

(e) 8 × 100 = _____

Q3> Multiply the following:-

(a) 65
× 74

(b) 83
× 90

(c) 41
× 62

DELTA My NoteBook

Scanned with CamScanner

Sant Nirankari Public School, Malviya Nagar

Class : IV Sub : Mathematics

Worksheet - 4 Date : 11/4/2020

(Money)

Q1> Convert the following :-

Hint : 1 rupee = 100 paise

Multiply

1 rs = 100 p

Divide.

(a) ₹ 2 = 200 p

(b) ₹ 13 = _____ p

(c) ₹ 160 = _____ p

(d) 10 paise = $\frac{10}{100}$ = ₹ 0.10

(e) 20 p = ₹ _____

(f) 185 p = ₹ _____

Q2> Add :-

(a) ₹ 70.20 and ₹ 80.50

Hint:

₹ 70.20
+ ₹ 80.50
₹ 150.70

Scanned with CamScanner

(b) ₹ 4.75 and ₹ 92.25

(c) ₹ 509.50 and ₹ 225.75

Q3> Subtract:-

(a) ₹150.60 from ₹500

Hint:

₹ 500.00
- ₹ 150.60
₹ 349.40

(b) ₹ 120.50 from ₹180

(c) ₹ 70.70 from ₹ 100

(d) ₹ 150.75 from ₹ 350.50

Q4> Fill in the blanks:-

(a) 1 Rupee = _____ paise

(b) _____ 25 paise coins make 1 Rupee.

(c) P stands for _____ and Re stands for _____

(d) _____ P = half of 1 rupee.

Scanned with CamScanner

Sant Nirankari Public School, Malviya Nagar

Class: IV Sub: Maths

Date / / Page no. 1

Worksheet-5

(Number)

Date: 15/4/2020

Q1> Write the place value and face value of the encircled digits:

(a) 5(6)258

Hint:

Place value = 6000

Face value = 6

(b) 26210 6

(c) 5(9)137

Q2> Write in expanded form:-

(a) 46,925

(b) 25,47,923

(c) 1,87,504

Hint: 1,00,000 + 80,000 + 7000 + 500 + 0 + 4

Q3> Write in short form:-

(a) 8000000 + 800000 + 9000 + 900 + 90 + 9 =

Hint: 88,09,999

(b) 20000 + 3000 + 500 + 90 + 4

(c) 1000000 + 90000 + 1000 + 200 + 3

DELTA My NotoBook

Scanned with CamScanner

Q4> Fill in the blank using > or < :-

(a) 7,14,935 ☐ 7,41,395
(b) 31,43,434 ☐ 31,44,344
(c) 4,18,689 ☐ 4,18,688

Q5> Arrange numbers in ascending order.

(a) 6,14,945 ; 6,41,945 ; 6,14,495 ; 6,49,145

Hint: 6,14,495 ; 6,14,945 ; 6,41,945 ; 6,49,145

(b) 71,823 ; 70,823 ; 77,823 ; 77,032
(c) 9,90,90,982 ; 9,90,30,900 ; 27,90,30,900

Q6> Arrange numbers in descending order.

(a) 73,493 ; 73,504 ; 73,500.

Hint: 73,504 ; 73,500 ; 73,493

(b) 1,92,440 ; 4,39,499 ; 2,44,750
(c) 83,49,378 ; 83,50,448 ; 83,58,261

Scanned with CamScanner

Sant Nirankari Public School, Malviya Nagar

Class: IV Sub: Maths

Worksheet-6

(Numbers) Date: 18/4/2020

Q1) Write the face value of each digits for the following numbers

(a) 16,235

Hint: 1 6 2 3 5
↓ ↓ ↓ ↓ ↓
1 6 2 3 5 ← Face value

(b) 98,76,547

(c) 1,23,056

Q2) Write the place value of each digit for the following numbers.

(a) 21,30,266 Place Value

Hint

6 × 1 = 6
6 × 10 = 60
2 × 100 = 200
0 × 1000 = 0
3 × 10000 = 30000
1 × 100000 = 100000
2 × 1000000 = 2000000

(b) 87,61,428

(c) 53,27,166

Scanned with CamScanner

Date / / Page no.

Q3) Write in expanded form:-

Hint
(a) 21,056 = 20000+1000+0+50+6

(b) 9,12,861
(c) 29,02,983

Q4) Write in standard (short) form:-

Hint
(a) 50,000+1000+400+30+9 = 51,439

(b) 40,00,000+30+4
(c) 8,00,000 + 20,000 + 600 + 7

Q5) Write the face value and place value of 7 in numbers 7,77,777

Q6) Answer the following:-

(a) What are the smallest and the greatest 5-digit numbers?
(b) How many places does the thousands period have?
(c) What are the smallest and the greatest 6-digit numbers?
(d) What are the smallest and the greatest 7-digit numbers?

Scanned with CamScanner

Sant Nirankari Public School
Malviya Nagar
Class: IV Sub: Maths

Date / / Page no. 1

Submission Date: 25/4/20

Worksheet - 7 Date: 22/4/20
(Numbers)

Q1> Write the predecessor and the successor of the following :-

(a) 21,523

Hint:

Predecessor	Number	Successor
21522	21523	21524

(b) 12,570
(c) 79,00,035
(d) 3,40,025

Q2> Fill in the blanks with >, < or =.

(a) 12,876 ○ 43,267
(b) 6,17,325 ○ 6,17,325
(c) 5,07,152 ○ 73,005
(d) 12,928 ○ 12,937

Q3> Write the successor or predecessor to fill in the blanks.

Hint:

(a) 8,53,416; 8,53,417; 8,53,418; 8,53,419

(b) _____; _____; _____; 2,34,521

Scanned with CamScanner

(c) 99,999, _____ ; _____ ; _____

(d) _____ ; _____ ; _____ ; 10,00,000

Q4) Write the successor of greatest 5-digit number.

Hint:- Greatest 5-digit no. 99999

Q5) Write the predecessor of the smallest 6-digit number.

Hint: Smallest 6-digit no. 100000

Q6) What Roman numerals represent these numbers?

(a) 109 (b) 75 (c) 38 (d) 92

Q7) Write the value of the following:-

(a) LIV (b) CX (c) LXXX (d) LXV

Hint: L = 50 ; XC = 90 ; C = 100

Scanned with CamScanner