Sant Nirankari Public School
Worksheet 1 (2019 – 2020)
Subject – Maths
Class – II

Fill in the blanks:-

Q 1

i. _____ is the smallest 3 digit numbers.
ii. The place value of 7 in the numbers 579 is _____
iii. A number with 0,2,4,6, or 8 is called an _____number.
iv. A football has the shape of a _____.
v. _____has 3 digit and 3 vertices.

Q2

1 1 meter = _____
2 1 kilogram =_____
3 1 Liter =_____-----

Q 3 Draw the hands of the clock to indicate the time given .

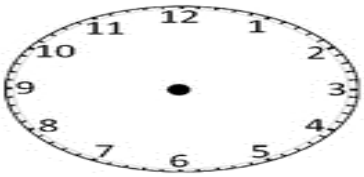

_____:_____

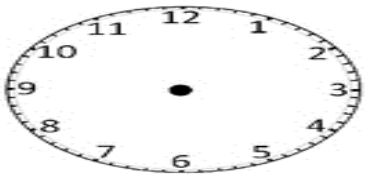

_____:_____

4: 30 9: 45

Q4 Solve the Following

H	T	O
	7	8
+	5	6

_____ _____

_____ _____

	T	O
	9	5
-	3	8

Q 5 Multiply : 129* 8 154 * 2

Q6 Divide using reapeated subtraction

42 ÷ 6 18÷2

Q7 Solve the words problem

A man brought a toy car for rupees 150.00 and cricket bat for rupees 375.00 . find the total amount he paid ? Sant nirankari public school

Circle the correct fraction from the given choices.

1. 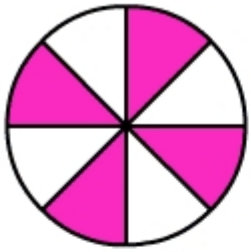

$\frac{3}{6}$ $\frac{3}{5}$ $\frac{4}{8}$

2. 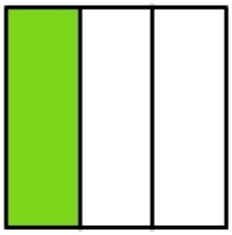

$\frac{4}{5}$ $\frac{1}{3}$ $\frac{3}{4}$

3. 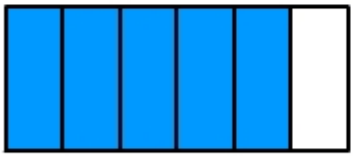

$\frac{5}{6}$ $\frac{3}{7}$ $\frac{1}{8}$

4. 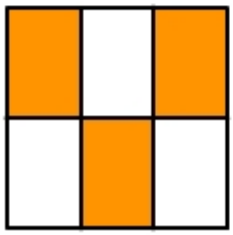

$\frac{2}{7}$ $\frac{4}{8}$ $\frac{3}{6}$